First Letter of Last Name

Write your name above this line

2283g Midterm
Dr. Brian Pagenkopf
Saturday, February 27, 2010
2:00 pm – 5:00

You may not leave the exam room within the first 30 minutes or the last 30 minutes. During the last 30 minutes when you finish do not bring your exam up to the front of the room until the exam time is over. No notes, books, calculators, cell phones, iPods, computers or electronics of any sort allowed. Please turn off the ringer on your phone now.

Be sure you have all of the exam pages.

6 — Atomic number
C — Symbol
12.011 — Atomic mass

PERIODIC TABLE OF THE ELEMENTS

Atomic masses are based on ^{12}C. Atomic masses in parentheses are for the most stable isotope.

Periods \ Groups	1A	IIA	IIIB	IVB	VB	VIB	VIIB	VIIIB	VIIIB	VIIIB	IB	IIB	IIIA	IVA	VA	VIA	VIIA	VIIIA
	1 H 1.00079																	2 He 4.00260
	3 Li 6.941	4 Be 9.01218											5 B 10.81	6 C 12..011	7 N 14.0067	8 O 15.9994	9 F 18.998403	10 Ne 20.179
	11 Na 22.98977	12 Mg 24.305											13 Al 26.98154	14 Si 28.0855	15 P 30.97376	16 S 32.06	17 Cl 35.453	18 Ar 39.948
	19 K 39.0963	20 Ca 40.08	21 Sc 44.9559	22 Ti 47.90	23 V 50.9415	24 Cr 51.996	25 Mn 54.9380	26 Fe 55.847	27 Co 58.9332	28 Ni 58.70	29 Cu 63.546	30 Zn 65.38	31 Ga 69.72	32 Ge 72.59	33 As 74.9216	34 Se 78.96	35 Br 79.904	36 Kr 83.80
	37 Rb 85.4678	38 Sr 87.62	39 Y 88.9059	40 Zr 91.22	41 Nb 92.9064	42 Mo 95.94	43 Tc (98)	44 Ru 101.07	45 Rh 102.9055	46 Pd 106.4	47 Ag 107.868	48 Cd 112.41	49 In 114.82	50 Sn 118.69	51 Sb 121.75	52 Te 127.60	53 I 126.9045	54 Xe 131.30
	55 Cs 132.9054	56 Ba 137.33	57 La 138.9055	* 72 Hf 178.49	73 Ta 180.9479	74 W 183.85	75 Re 186.207	76 Os 190.2	77 Ir 192.22	78 Pt 195.09	79 Au 196.9665	80 Hg 200.59	81 Tl 204.37	82 Pb 207.2	83 Bi 208.9804	84 Po (209)	85 At (210)	86 Rn (222)
	87 Fr (223)	88 Ra 226.0254	89 Ac 227.0278	† 104 Unq (261)	105 Unp (262)	106 Unh (263)												

*Lanthanide series

58 Ce 140.12	59 Pr 140.9077	60 Nd 144.24	61 Pm (145)	62 Sm 150.4	63 Eu 151.96	64 Gd 157.25	65 Tb 158.9254	66 Dy 162.50	67 Ho 164.9304	68 Er 167.26	69 Tm 168.9342	70 Yb 173.04	71 Lu 174.967

† Actinide series

90 Th 232.0381	91 Pa 231.0359	92 U 238.029	93 Np 237.0482	94 Pu (244)	95 Am (243)	96 Cm (247)	97 Bk (247)	98 Cf (251)	99 Es (252)	100 Fm (257)	101 Md (258)	102 No (259)	103 Lr (260)

page	points	
3	38	
4	12	
5	12	
6	12	
7	12	
8	7	
9	7	
	100	

_____

ID number

Draw a specific structure (no generic R groups) that has a pKa close to the number given.

-5	20
5	25
10	35
15	45

Rank the following from most reactive toward substitution under usual SN1 conditions with a #1, to the least reactive with a 6.

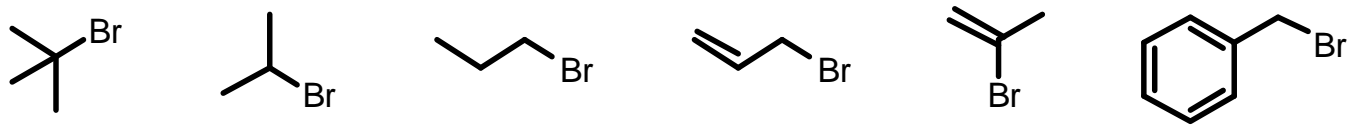

Identify the oxidation states of the indicated carbons.

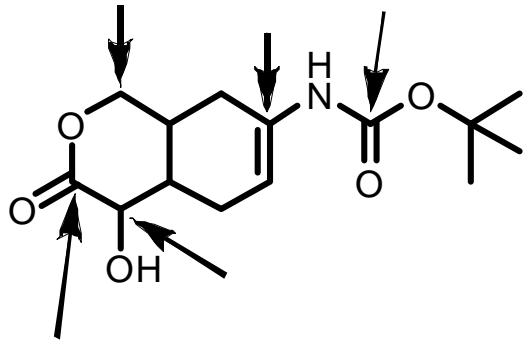

Show products for the following reactions. For some questions stereochemistry is a critical part of the answer for full marks.

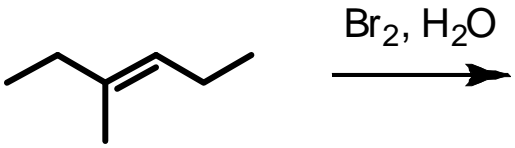

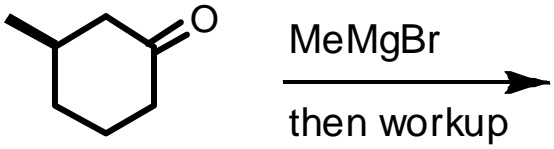

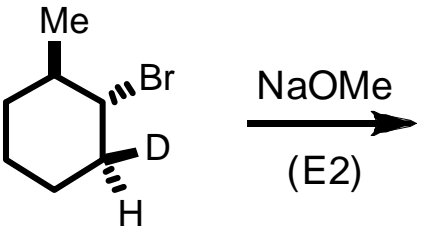

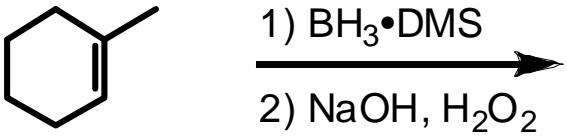

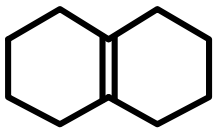

O_3; then Bu_3P

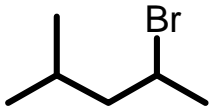

^tBuOK

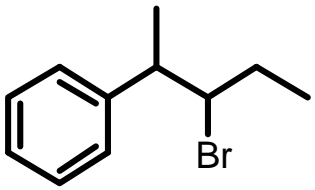

MeOH, cat. H_2SO_4

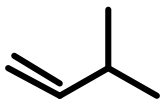

$C_{12}H_{18}O$

$Hg(OAc)_2$, H_2O

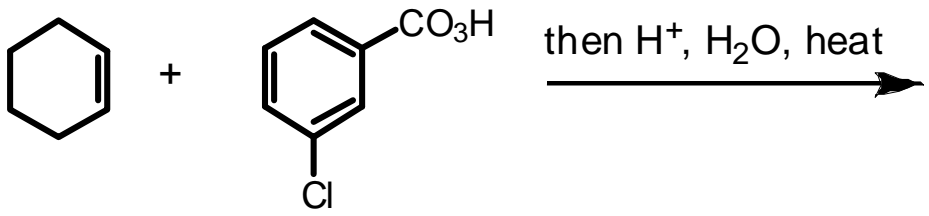

then $NaBH_4$

CO3H
Cl
then H+, H2O, heat

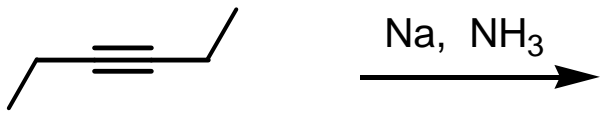
Na, NH3

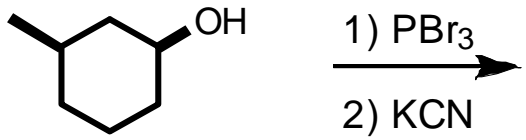
OH
1) PBr3
2) KCN

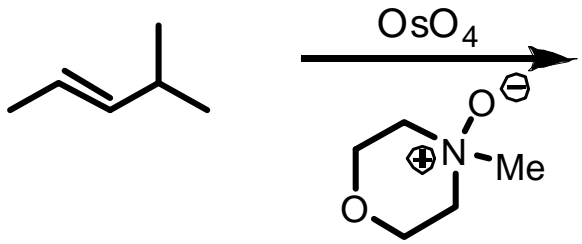
OsO4
O
N
Me
O

Provide reagents to effect the following transformations. More than one step may be required.

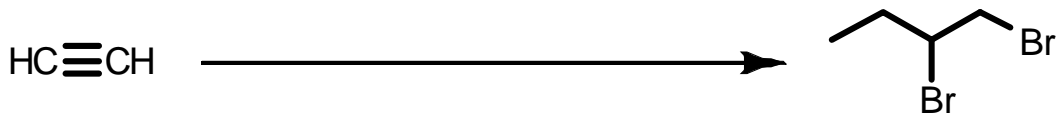

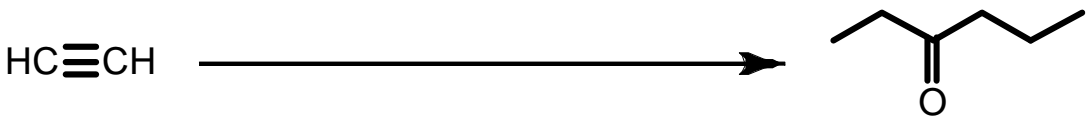

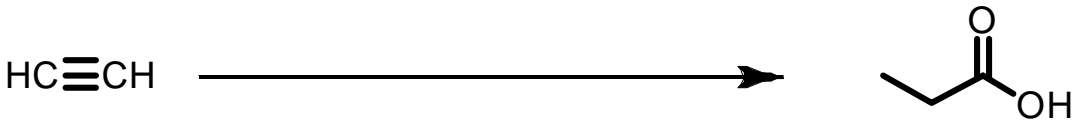

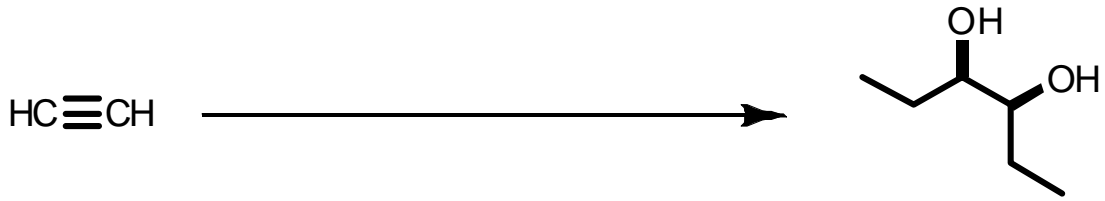

Provide a plausible mechanism for the following transformation.

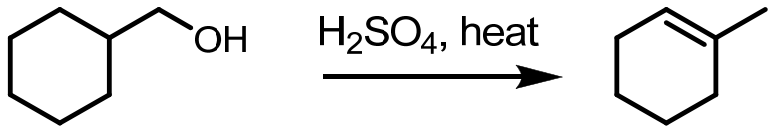

Predict the product and provide a plausible mechanism.

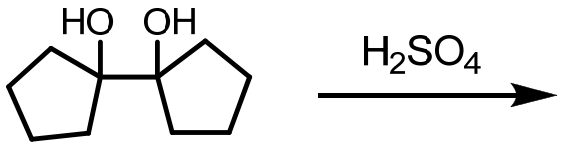